Volume of Rectangular Prisms

worksheet 5

Find the volume of each rectangular prism.

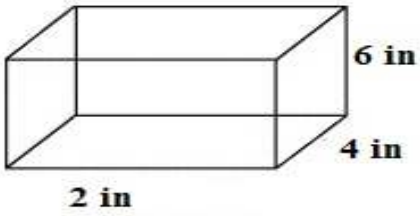

V _____

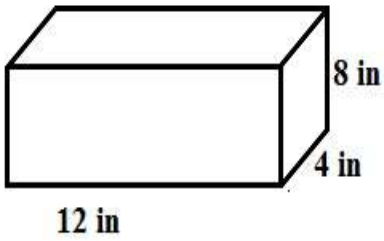

V _____

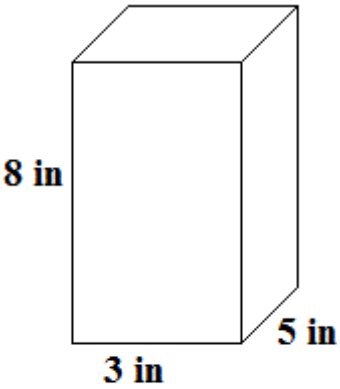

V_____

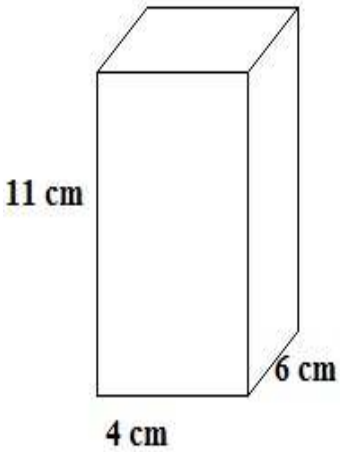

V_____

Volume of Rectangular Prisms

worksheet 5 answers

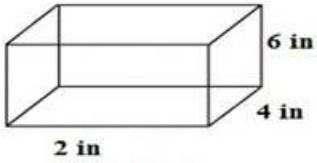

V 48 cm^3

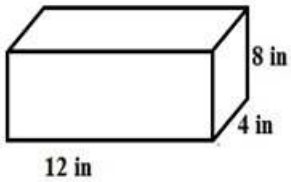

V 384 cm^3

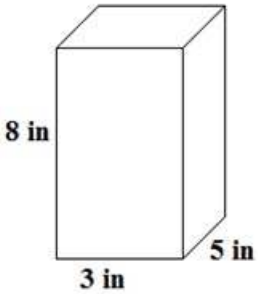

V 120 cm^3

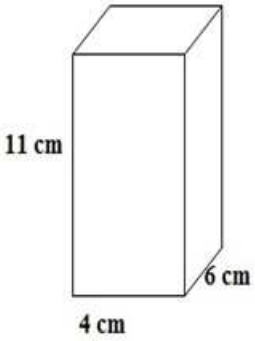

V 264 cm^3